Name: _____ Date: _____

Using a Common Protractor

Exercise One

1. Color the angles below, then use a common protractor to measure them:

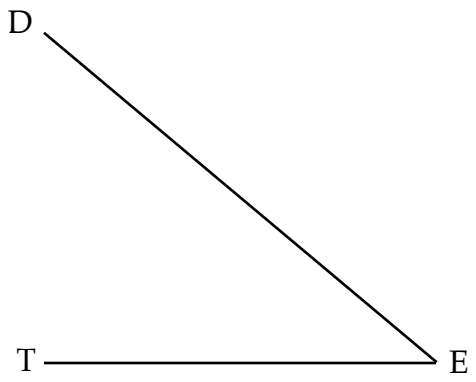

< TED = _____

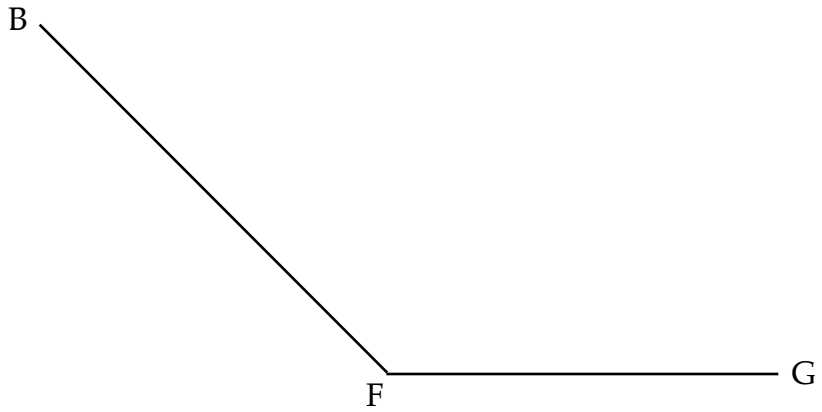

< BFG = _____

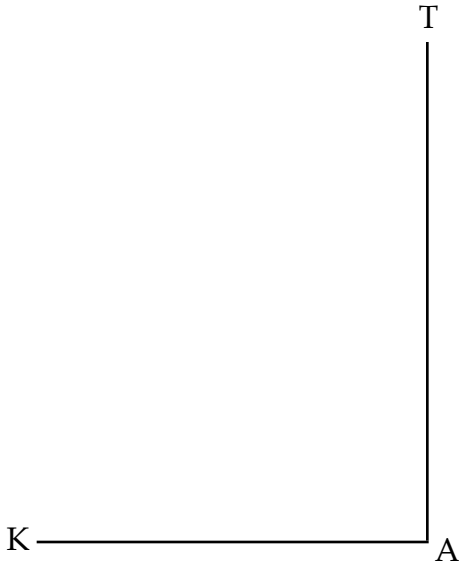

< KAT = _____

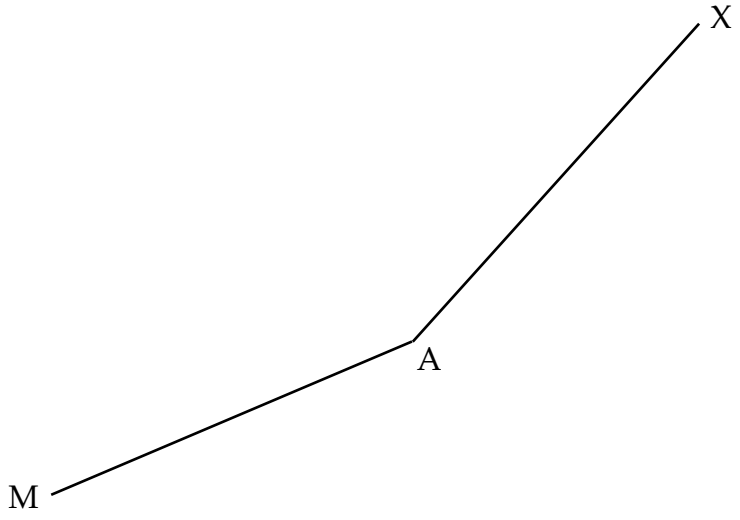

< MAX = _____

2. Use a protractor to draw the following angles on the back of this sheet:

a. 90˚ b. 60˚ c. 120˚ d. 52˚ e. 180˚